Algebra I
6.1 Warm-Up #1
Graphing Lines Review

Name: _____

Date: _____ Hour: ____

1.

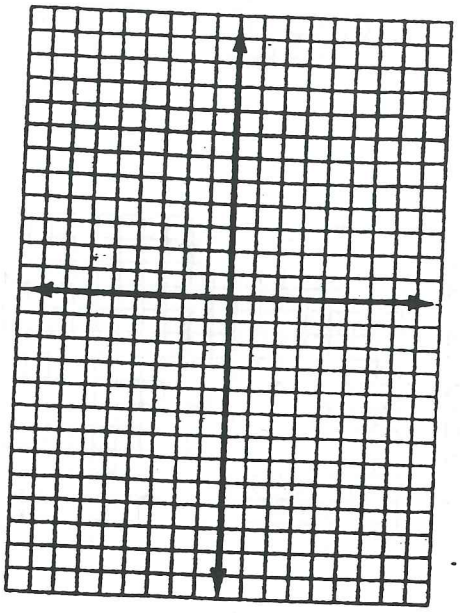

$x - y = -9$

x	y
0	0

2.

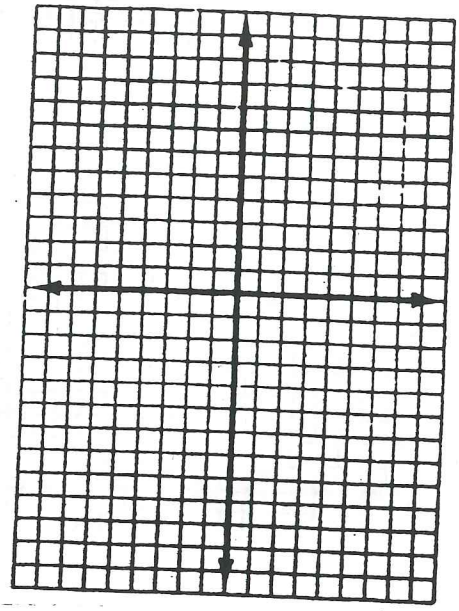

$y = -\frac{3}{4}x - 4$

3.

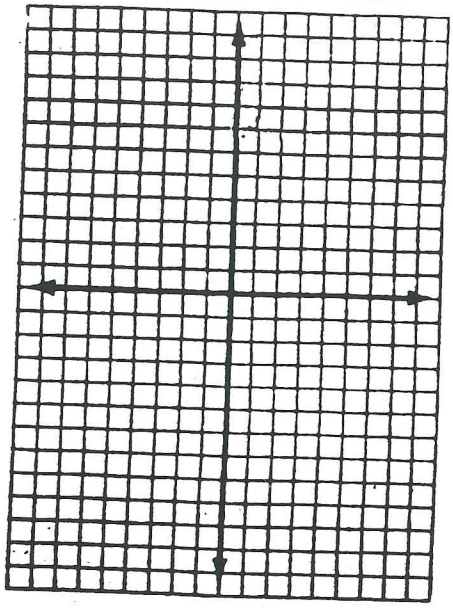

$y = -\frac{4}{5}x$

over